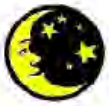

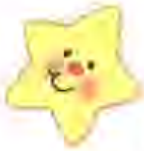

Wie spät ist es?

Trage die Uhrzeiten ein.

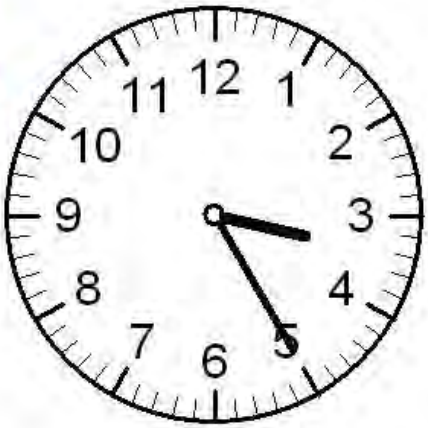

_____ Uhr

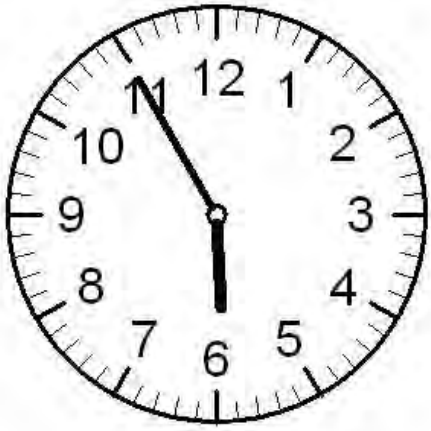

_____ Uhr

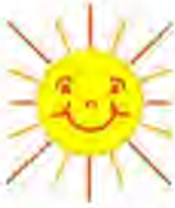

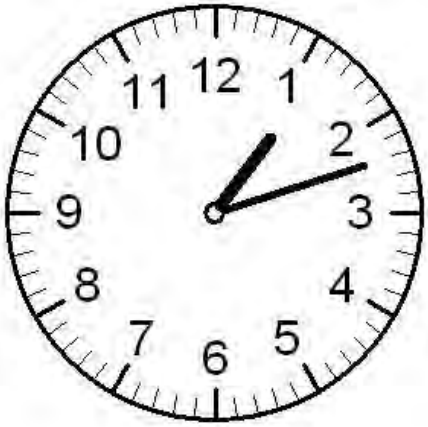

_____ Uhr

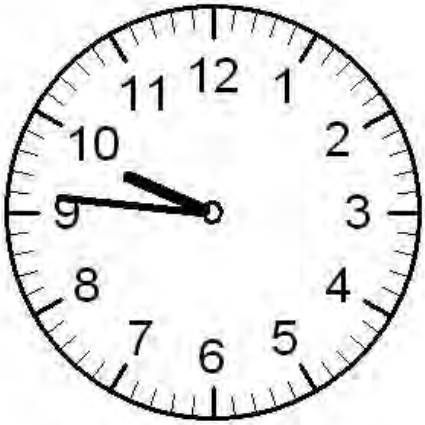

_____ Uhr

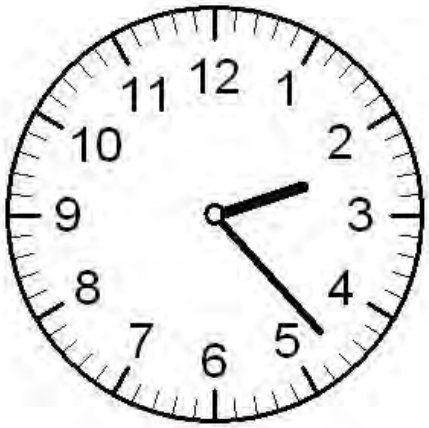

_____ Uhr

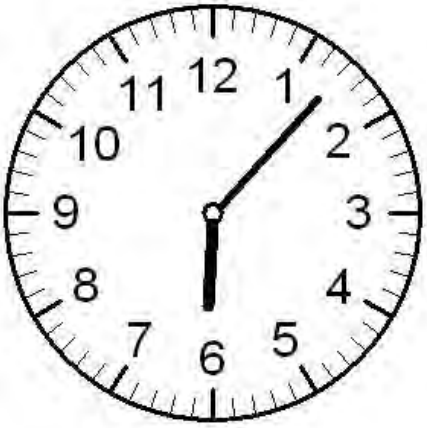

_____ Uhr

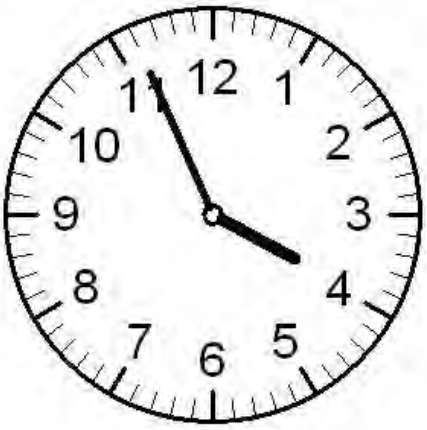

_____ Uhr

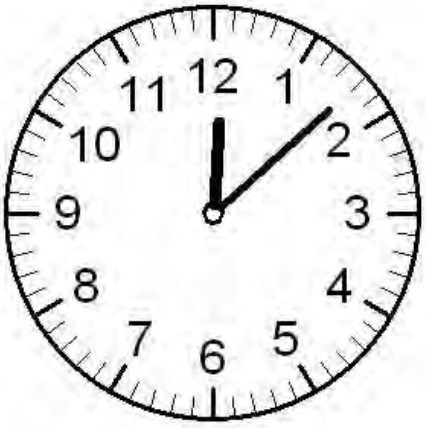

_____ Uhr

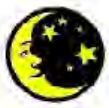

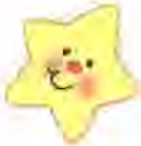

Es ist.....Uhr?

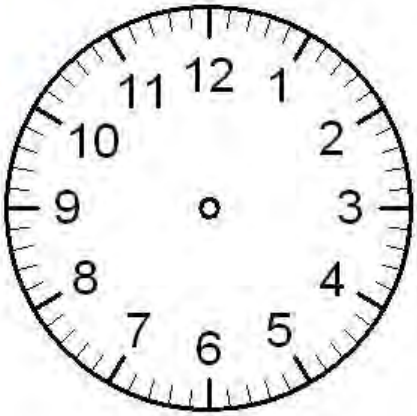

Male die Zeiger in die Uhren.

16:12 Uhr

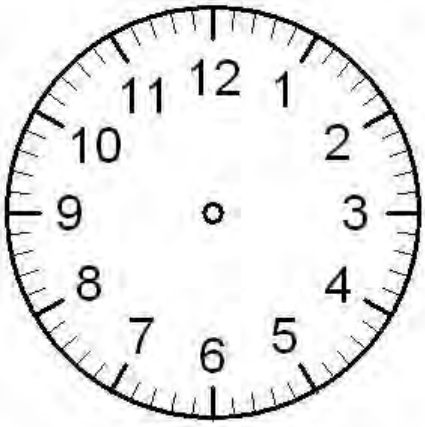

9:24 Uhr

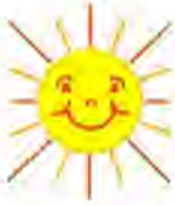

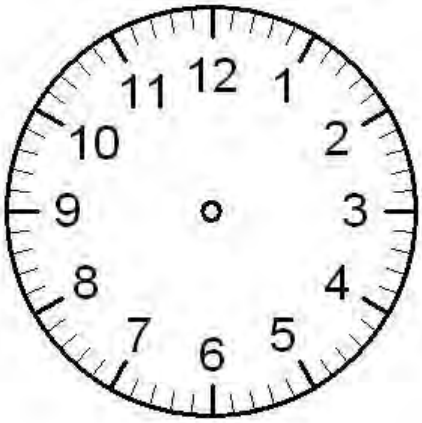

13:34 Uhr

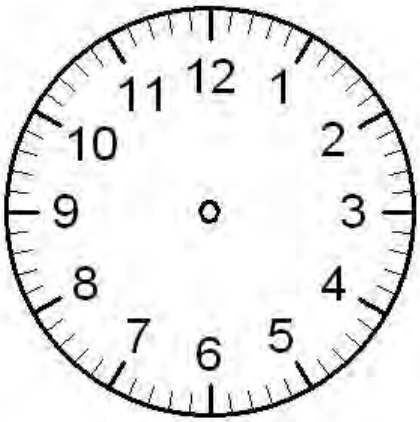

17:25 Uhr

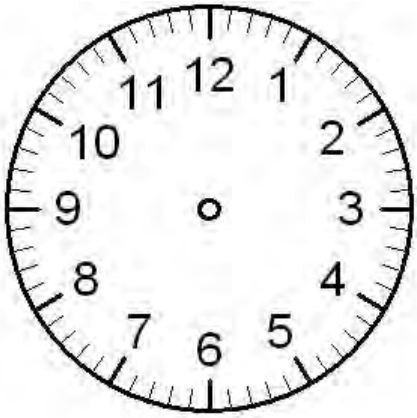

11:05 Uhr

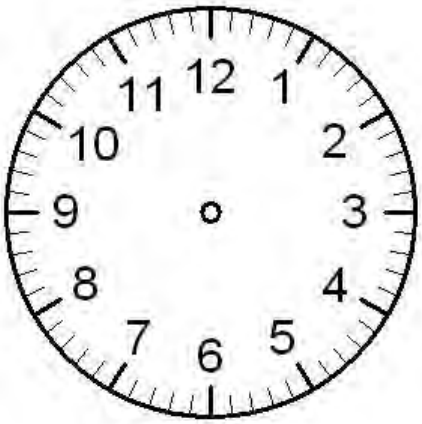

23:19 Uhr

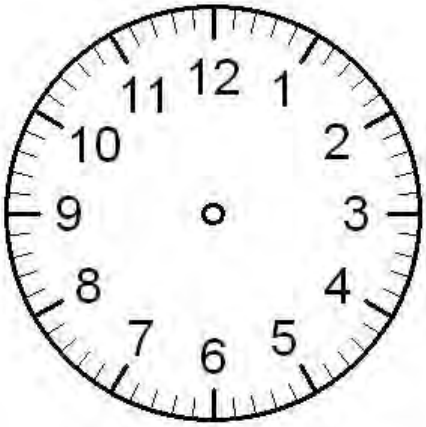

7:36 Uhr

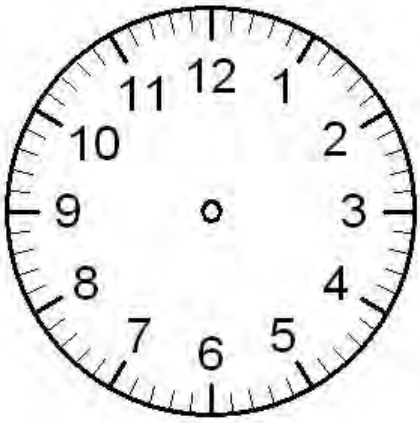

19:03 Uhr