Thema : SCHULE 1

Kreise jene Bilder ein, die um 90° nach links gedreht wurden?

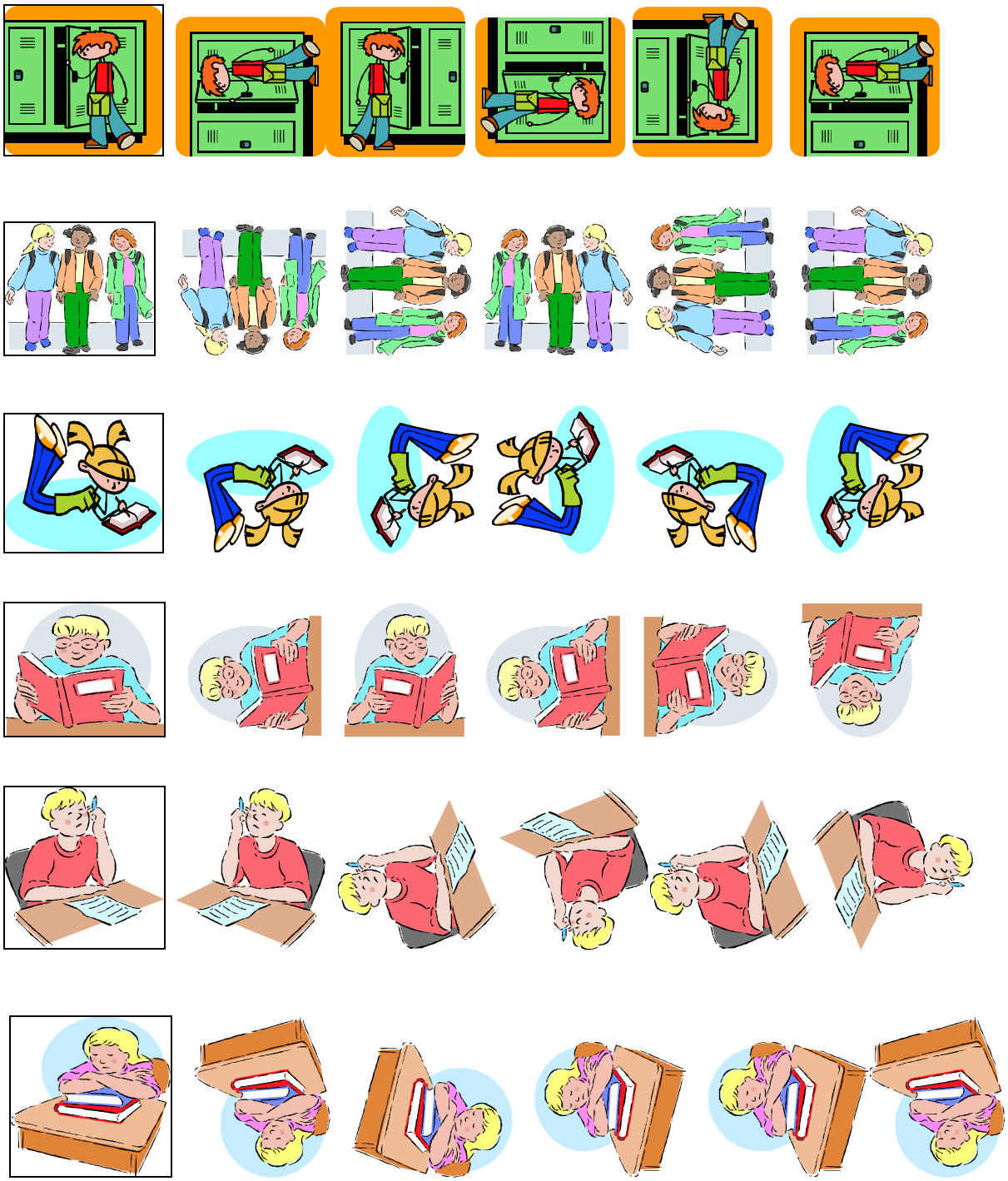

© Mag. Christina Cech, September 2009

Thema : SCHULE

Kreise jene Bilder ein, die um 90° nach rechts gedreht wurden?

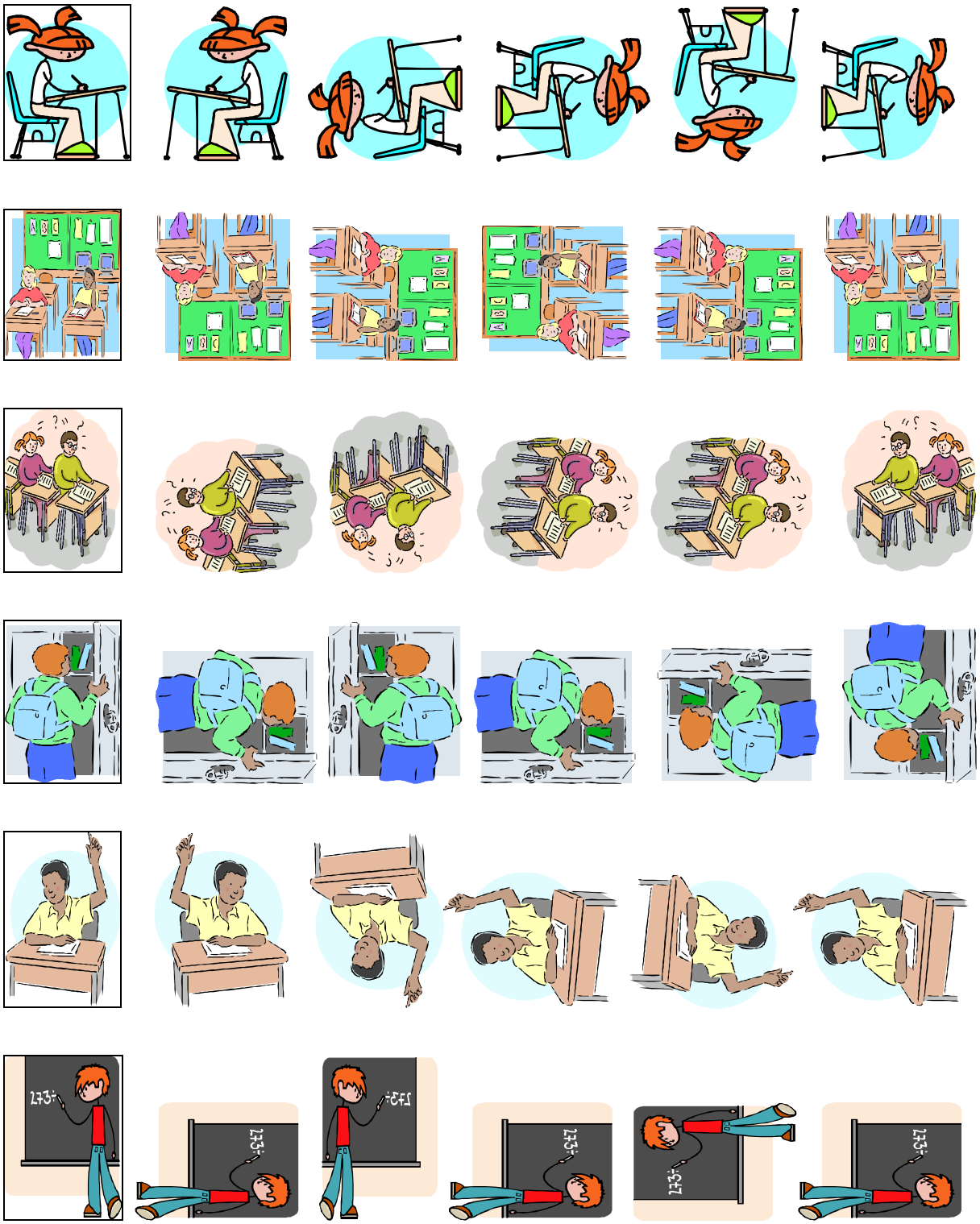

© Mag. Christina Cech, September 2009

Thema : SCHULE

Kreise jene Bilder ein, die um 90° nach links gedreht wurden?

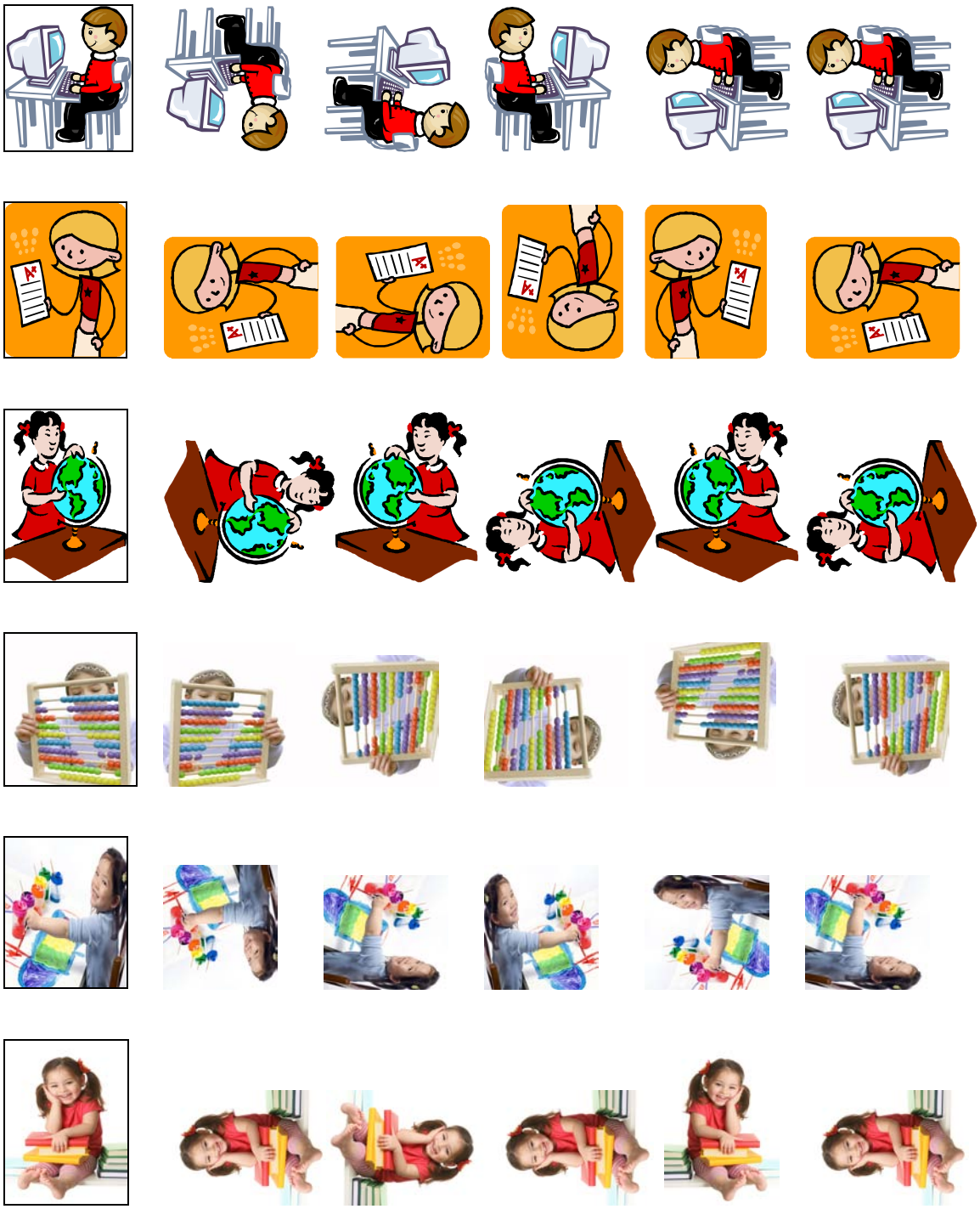

© Mag. Christina Cech, September 2009

Thema : SCHULE

Kreise jene Bilder ein, die um 90° nach rechts gedreht wurden?

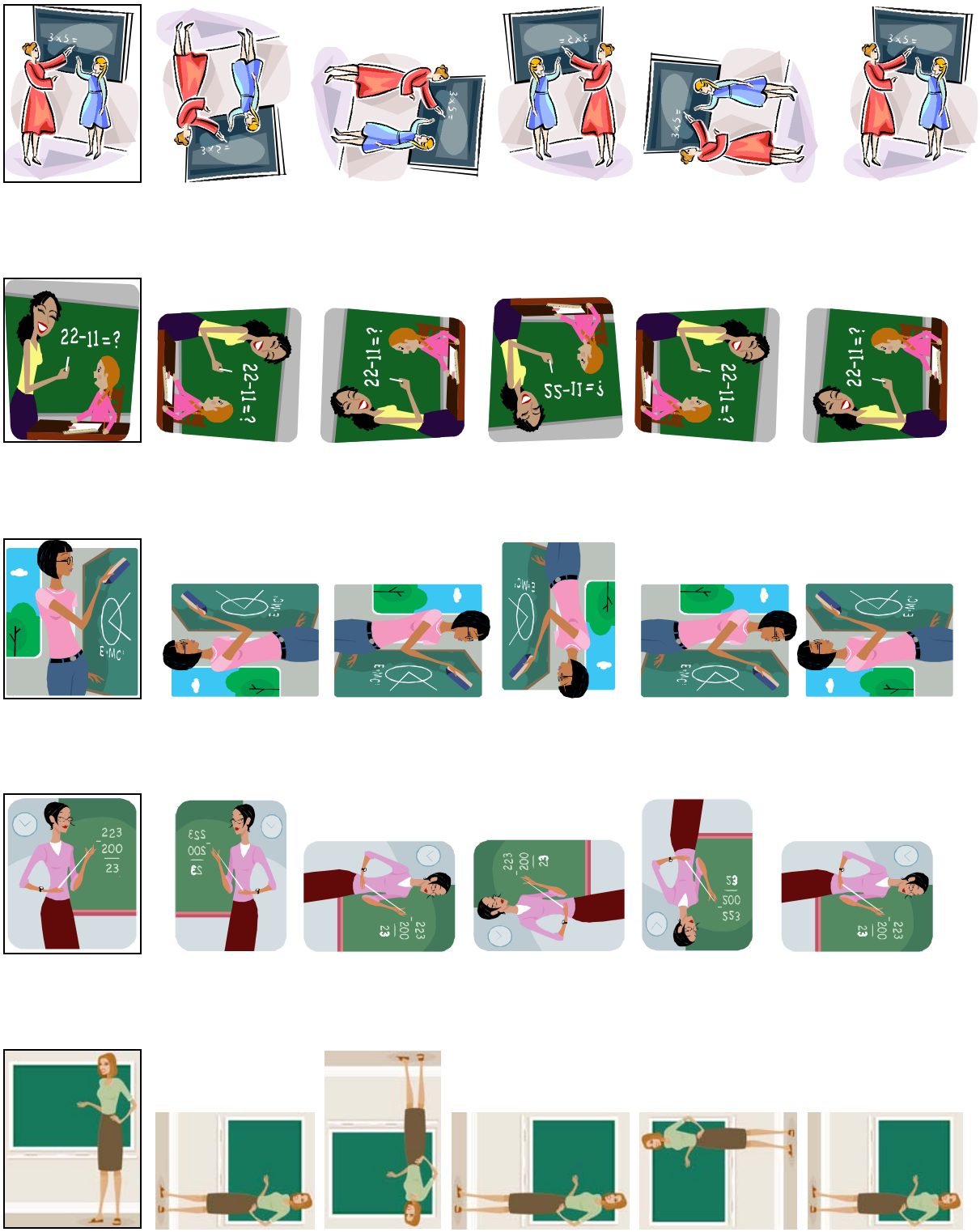

© Mag. Christina Cech, September 2009

Thema : SCHULE

Kreise jene Bilder ein, die um 90° nach links gedreht wurden?

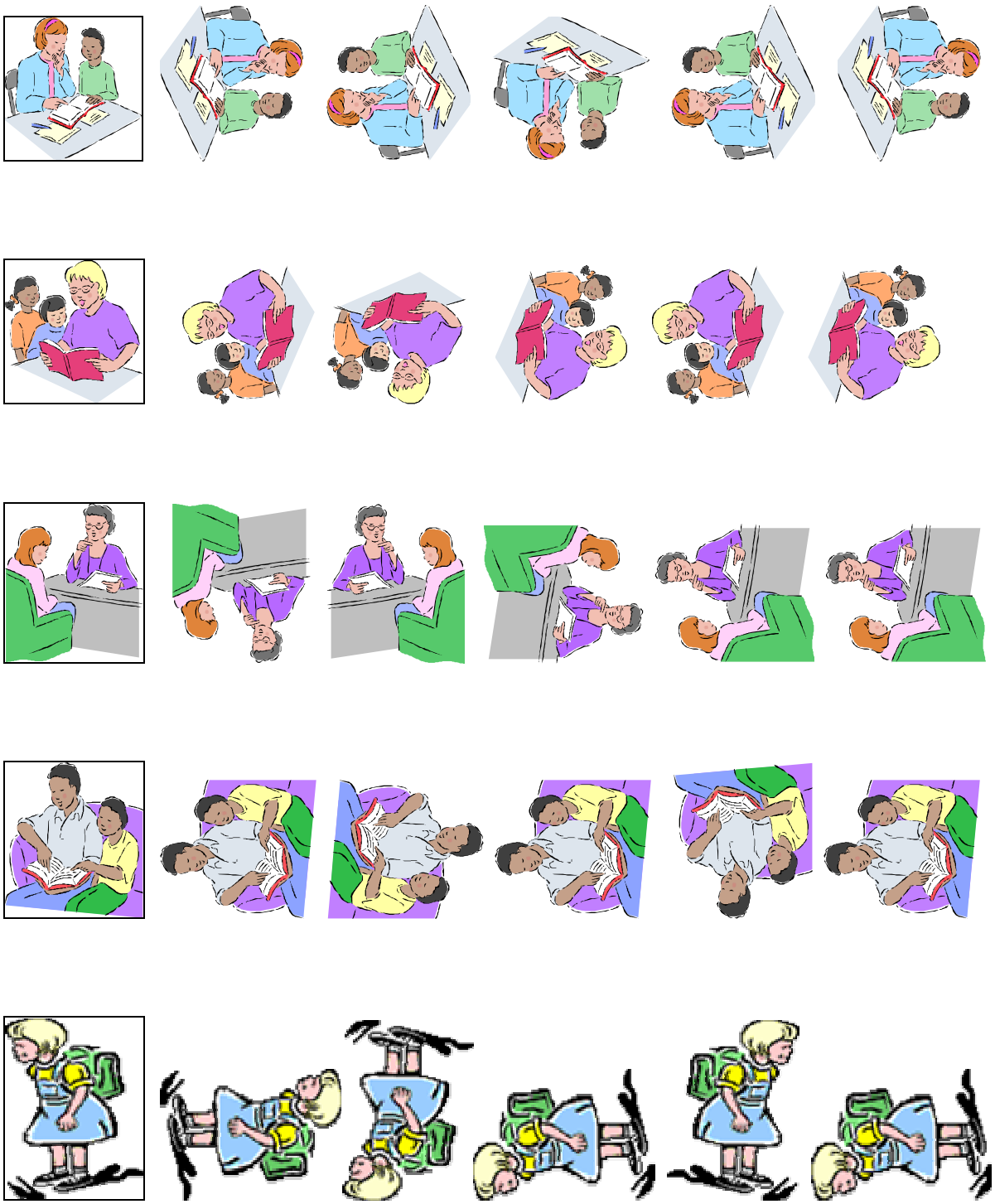

© Mag. Christina Cech, September 2009

Thema : SCHULE 2

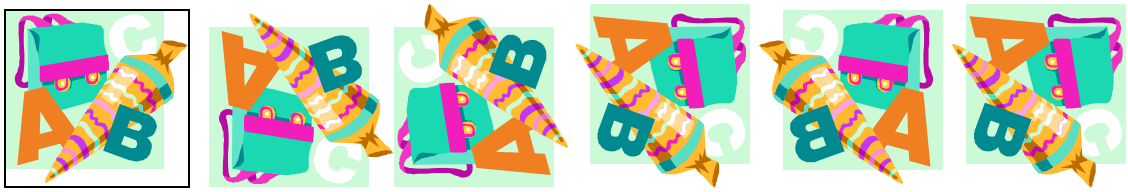

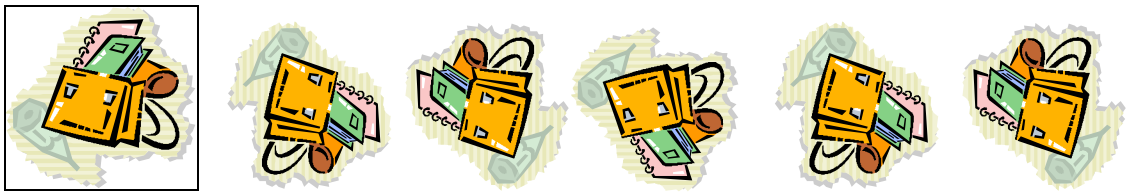

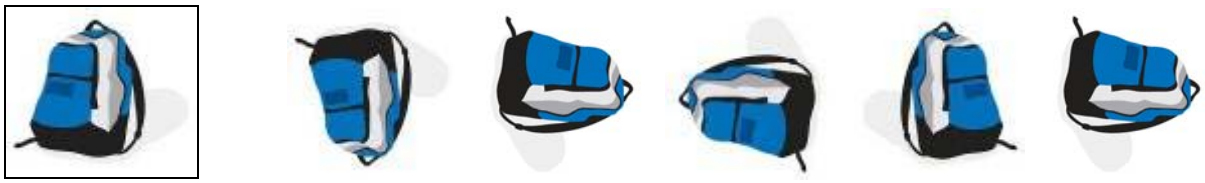

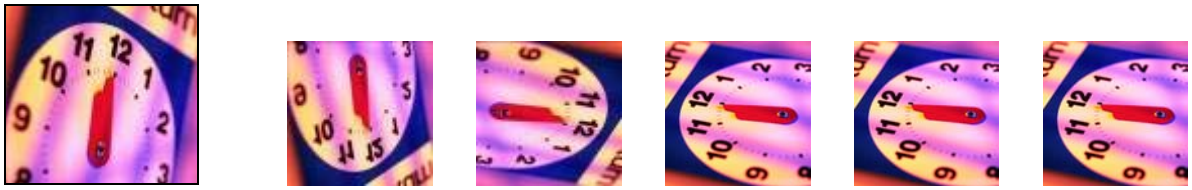

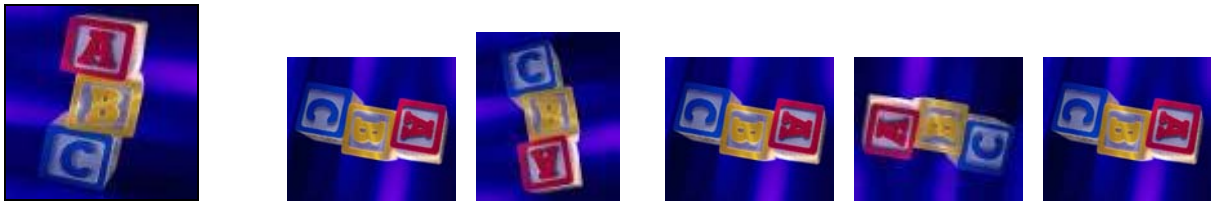

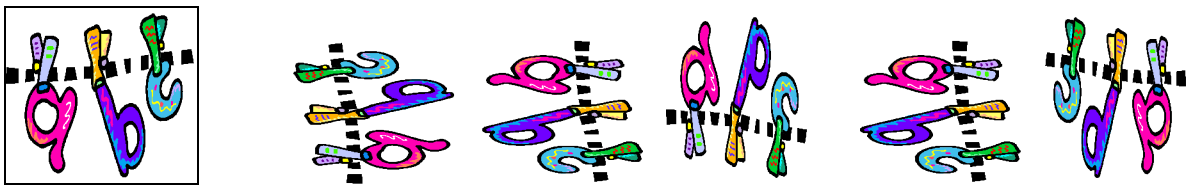

Kreise jene Bilder ein, die um 90° nach rechts gedreht wurden?

© Mag. Christina Cech, September 2009

Thema : SCHULE

Kreise jene Bilder ein, die um 90° nach links gedreht wurden?

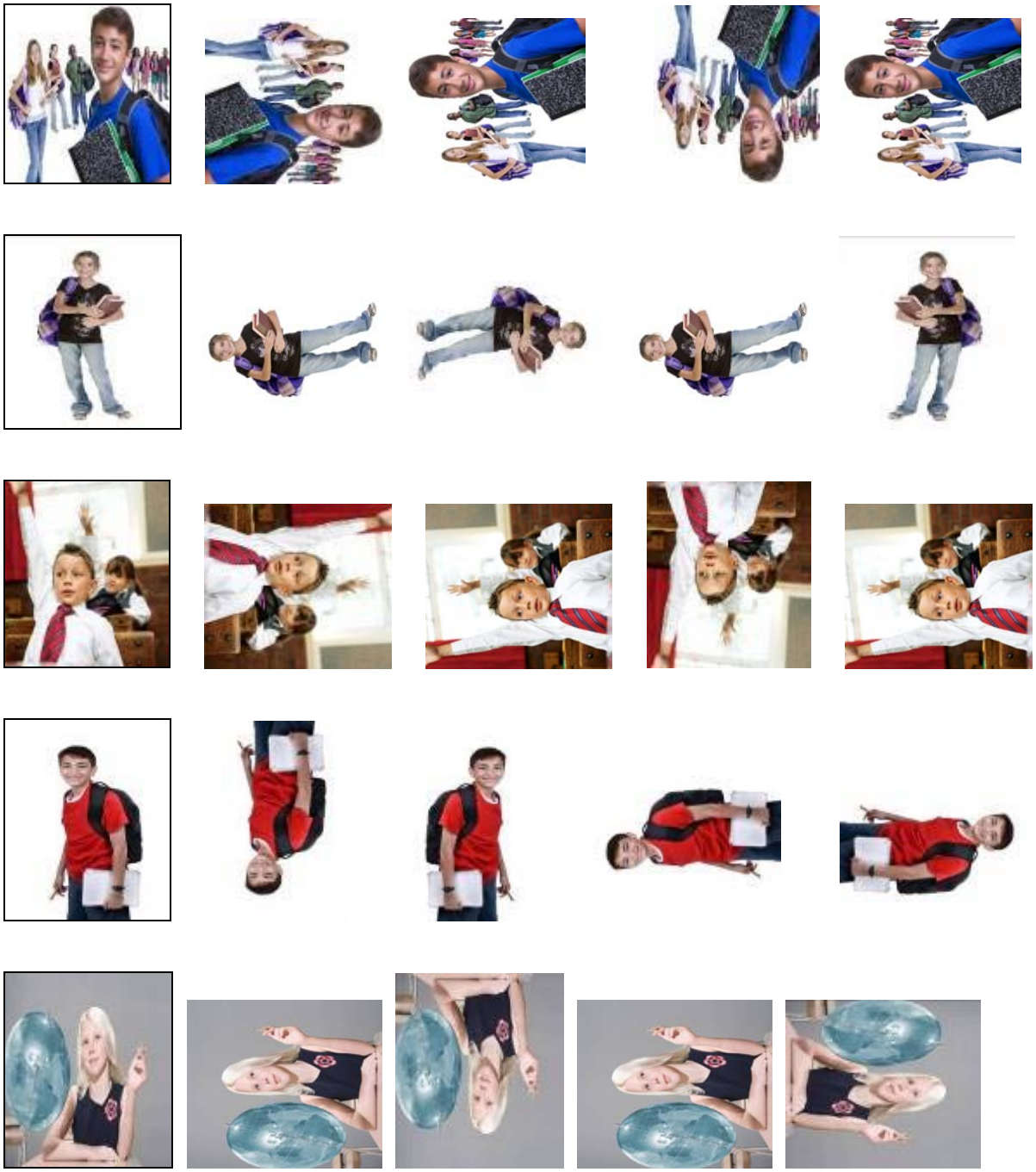

© Mag. Christina Cech, September 2009

Thema : SCHULE 3

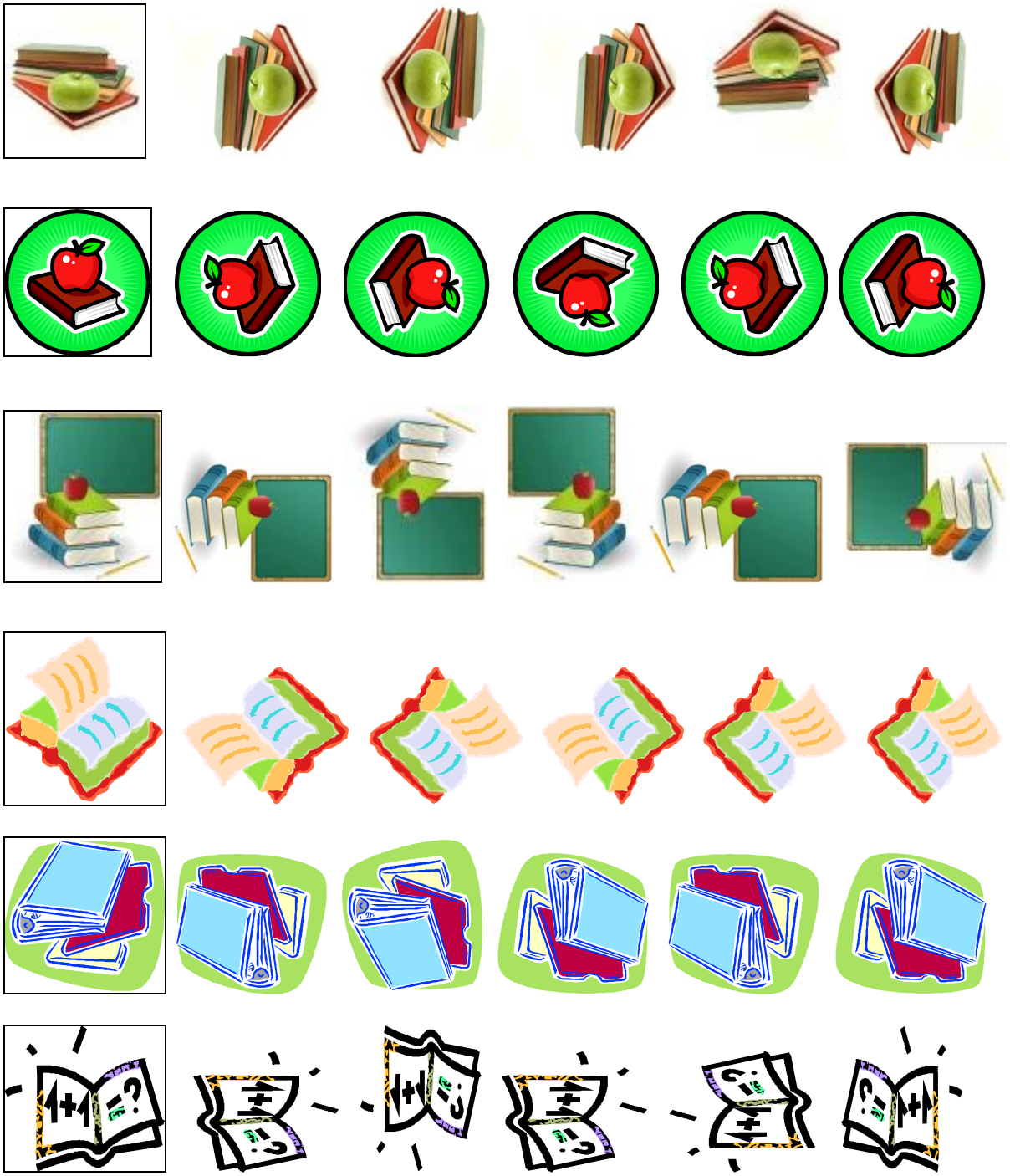

Kreise jene Bilder ein, die um 90° nach rechts gedreht wurden?

© Mag. Christina Cech, September 2009

Thema : SCHULE

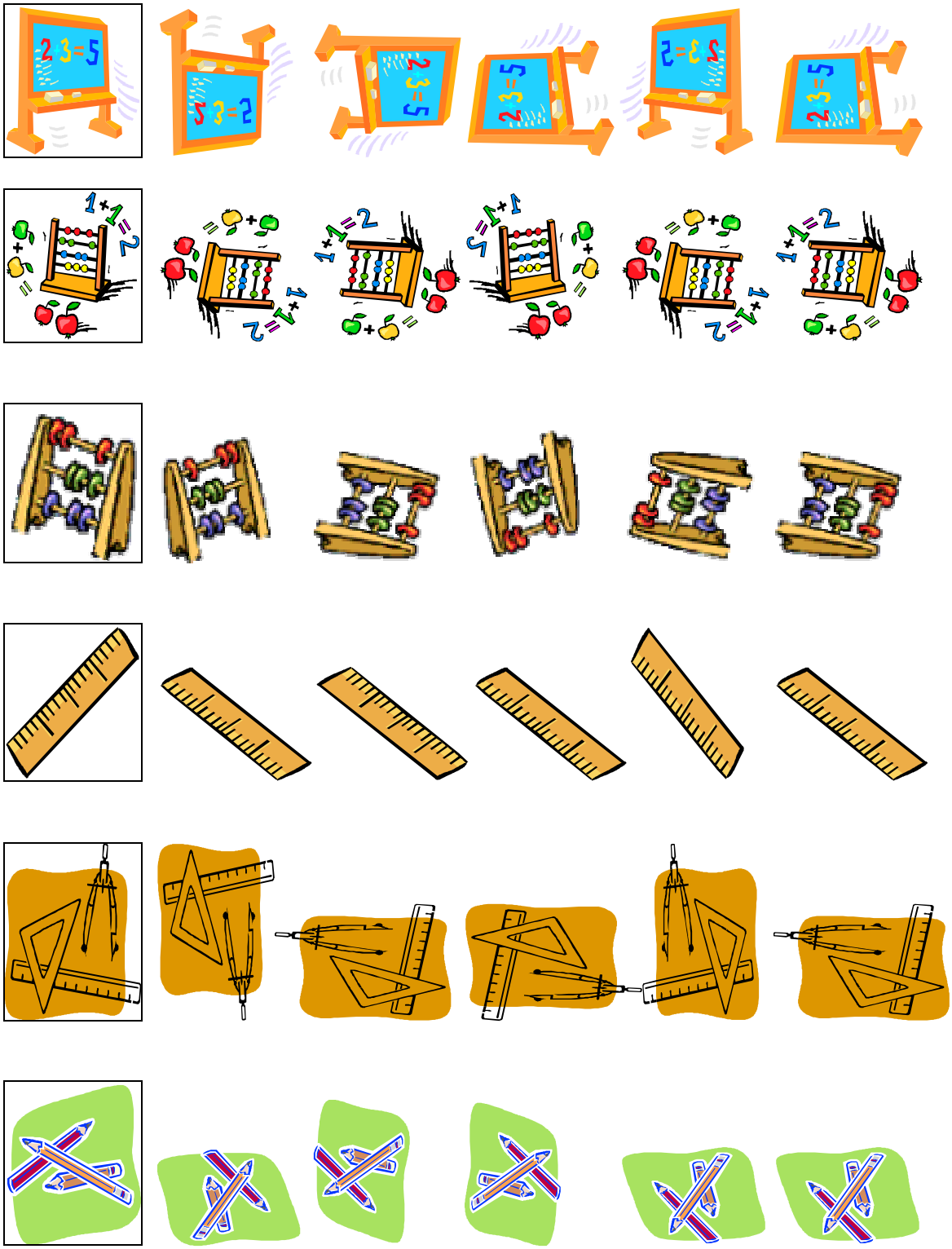

Kreise jene Bilder ein, die um 90° nach links gedreht wurden?

© Mag. Christina Cech, September 2009

Thema : SCHULE

Kreise jene Bilder ein, die um 90° nach rechts gedreht wurden?

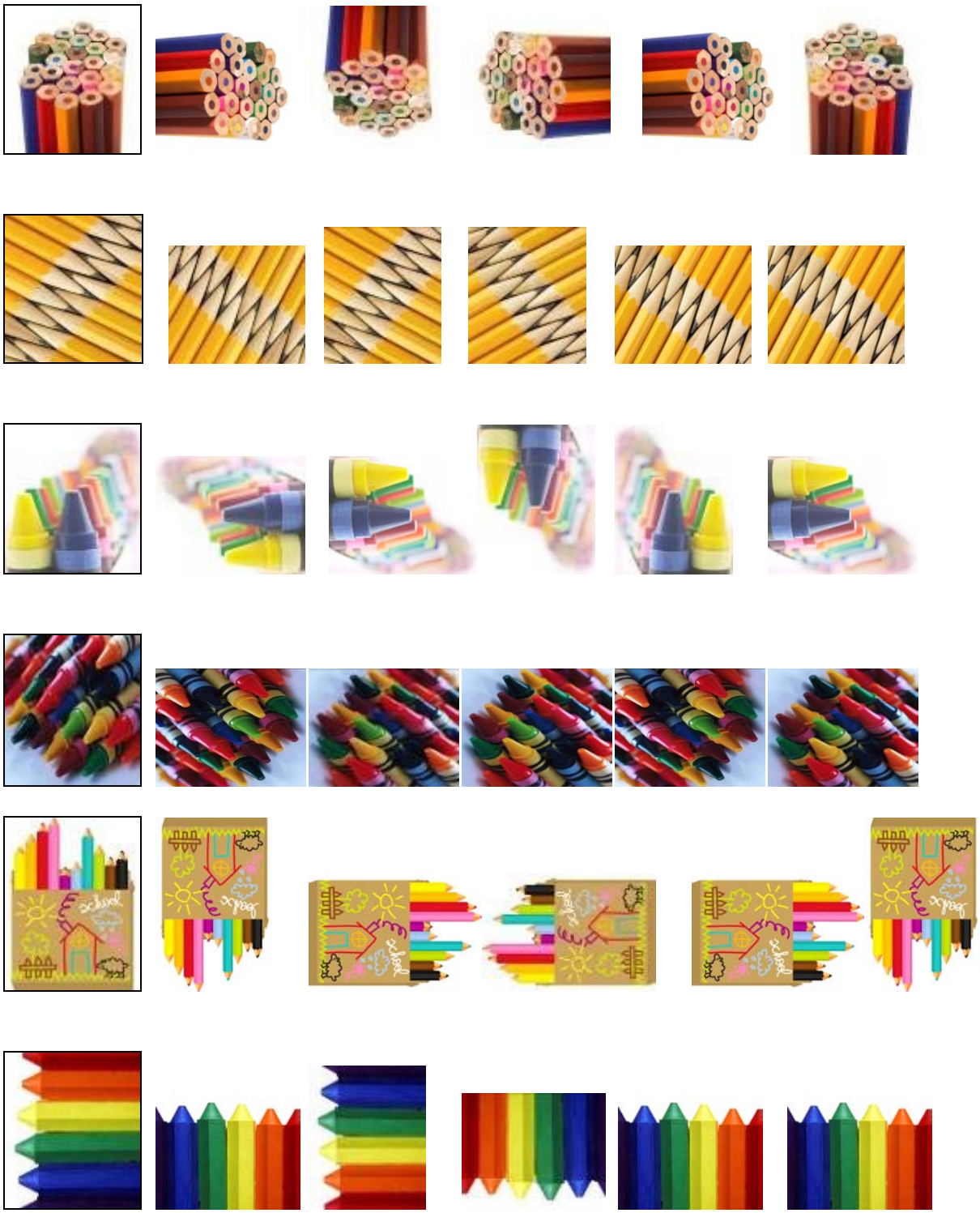

© Mag. Christina Cech, September 2009