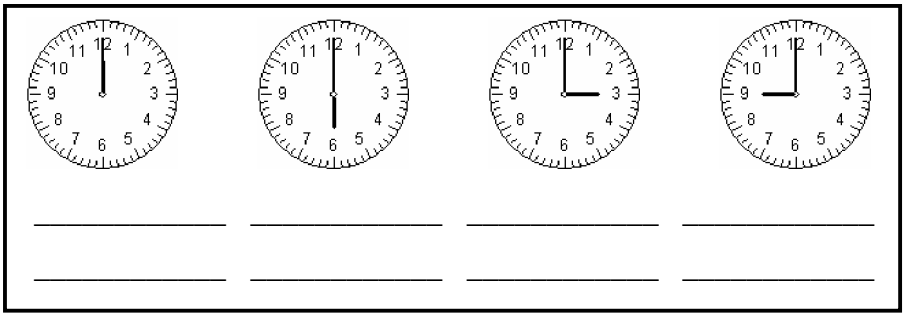

In jede Reihe hat sich eine Uhr eingeschlichen, die nicht im oberen Kästchen zu sehen ist. Findest du sie? Kreuze in der Tabelle an. Profis schreiben unten noch die Uhrzeiten auf.

	A	B	C	D	E	F	G
1					X		
2							
3							
4							
5							
6							
7							

	A	B	C	D	E	F	G
1					1.00 / 13.00		
2							
3							
4							
5							
6							
7							

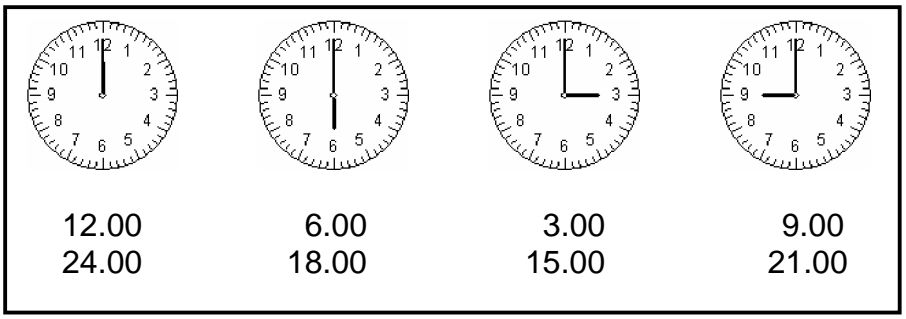

	A	B	C	D	E	F	G
1					X		
2				X			
3	X						
4				X			
5			X				
6	X						
7					X		

	A	B	C	D	E	F	G
1					1.00 / 13.00		
2				10.00 / 22.00			
3	2.00 / 14.00						
4				5.00 / 17.00			
5			7.00 / 19.00				
6	8.00 / 20.00						
7					4.00 / 16.00		