Immer zwei Werkzeuge sind gleich. Finde sie und schreibe Zahl und Buchstabe auf.

1	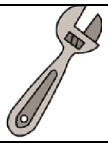		A	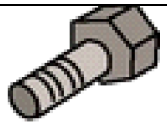
2	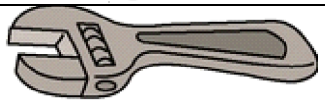		B	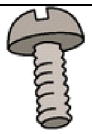
3	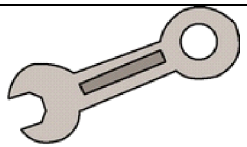		C	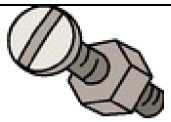
4	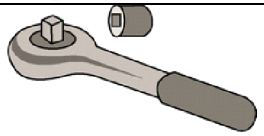		D	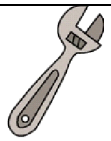
5	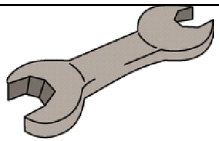		E	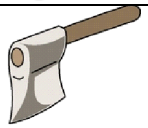
6	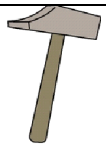		F	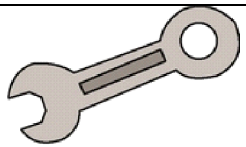
7	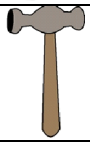		G	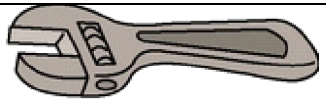
8	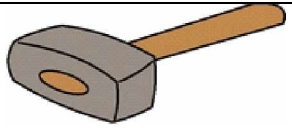		H	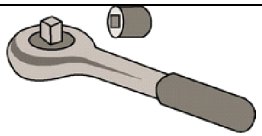
9	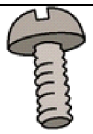		I	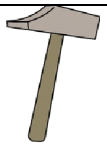
10	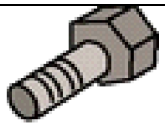		J	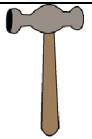
11	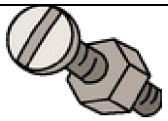		K	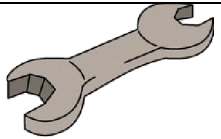
12	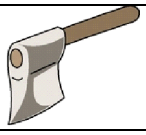		L	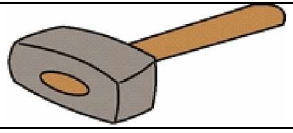
